Addition

Wrtie the number of fish on the line provided to create the equation.
Then add up the fish to solve the equation. Put your answer in the circle.

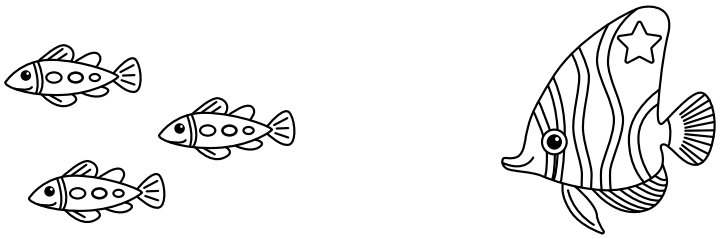

____ + ____ = ◯

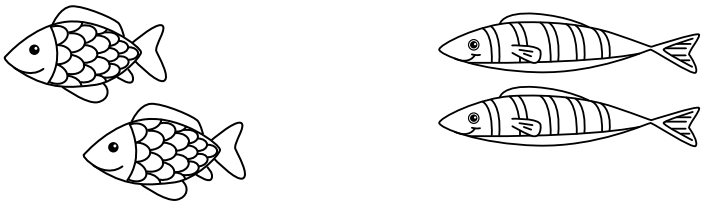

____ + ____ = ◯

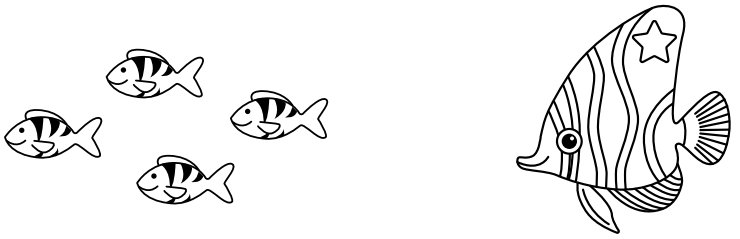

____ + ____ = ◯